WALT: Measure and calculate the perimeter of rectilinear and other shapes
GOLD WILF: Accurate measurement and appropriate units of measure

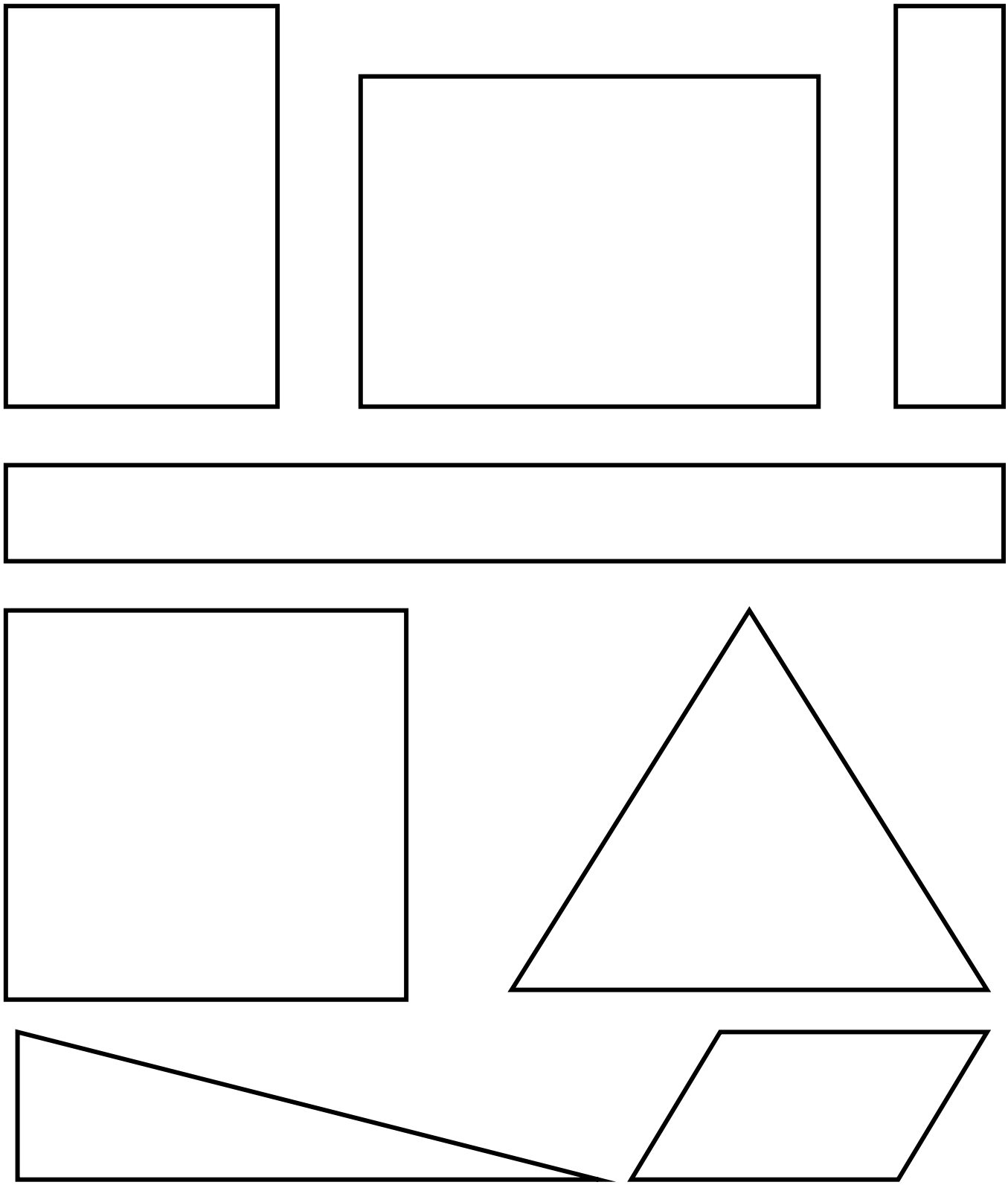

Using a ruler, measure the sides of each shape to calculate the **perimeter**. Label the length of each side in cm and mm. Show your working in your books.

Challenge
In your books, draw as many rectangles with a **total perimeter of 24cm**. Label the length of each side in cm. Write a calculation to show the perimeter of each shape.