WALT: Calculate the area of triangles

BRONZE WILF: Calculate the area of triangles by counting squares

Count squares to calculate the area of each triangle.

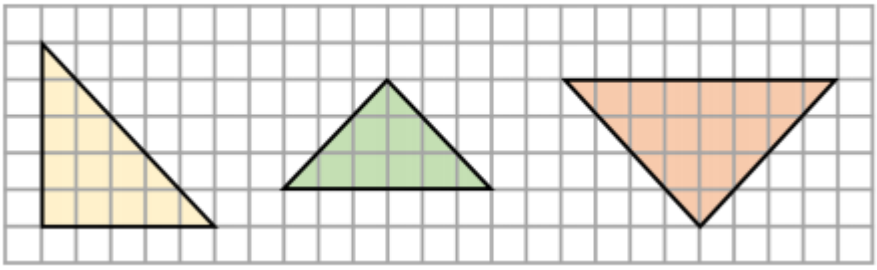

Estimate the area of each triangle by counting squares.

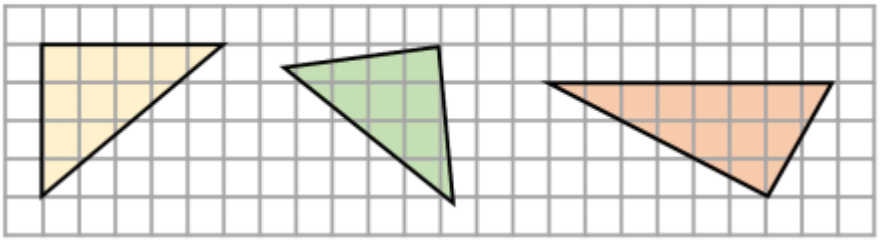

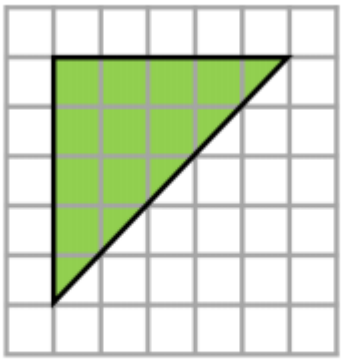

Mo says the area of this triangle is 15cm²
Is Mo correct? If not, explain his mistake.