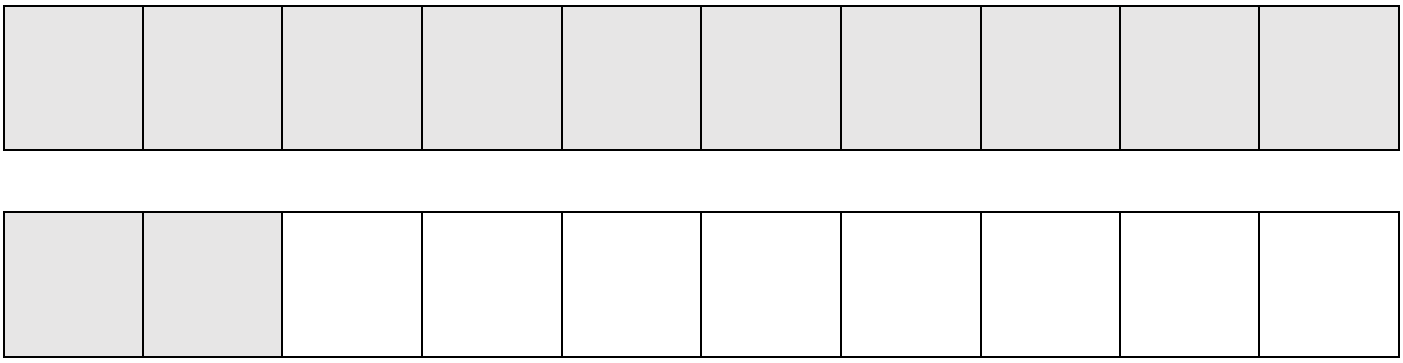

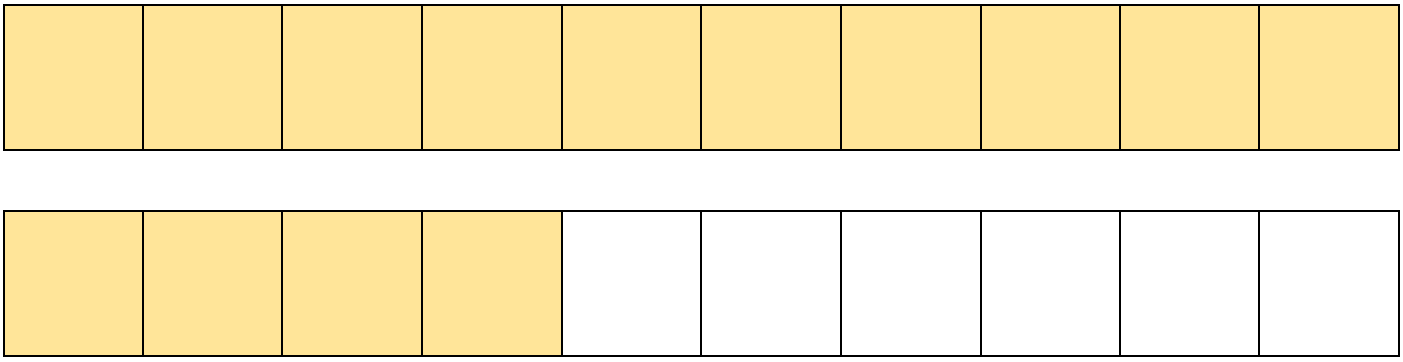

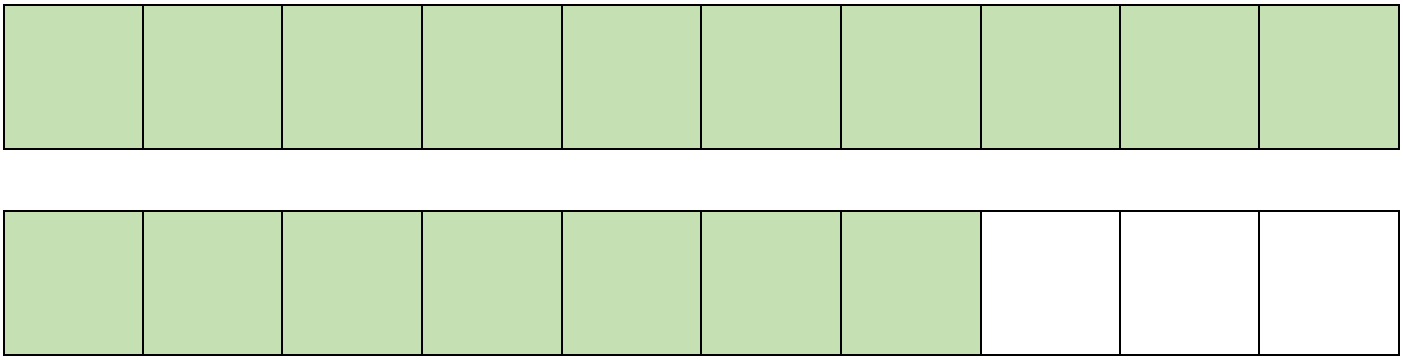

Using the 2 ten frames for addition to 20, can you write addition number sentences for the frames below?

Now make up some of your own using the blank frames.