TENS AND ONES

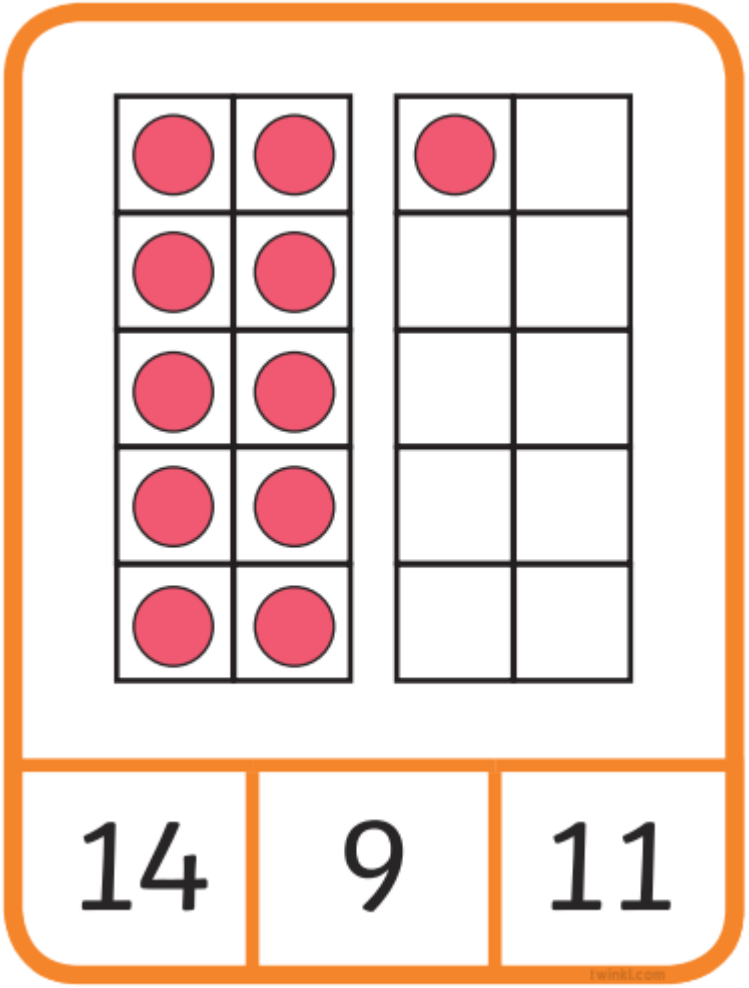
14
9
11

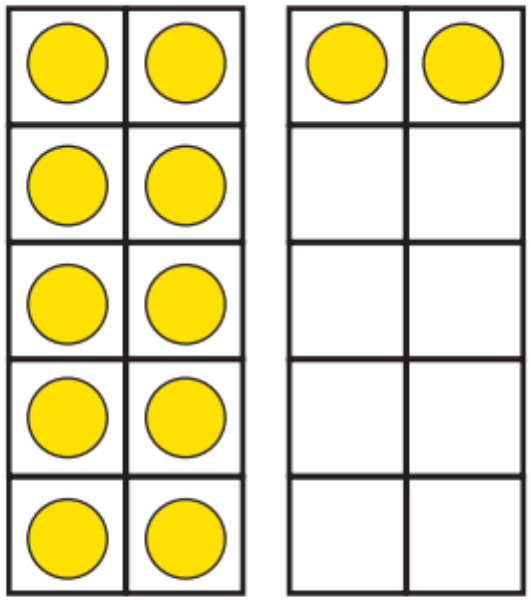

12	10	15

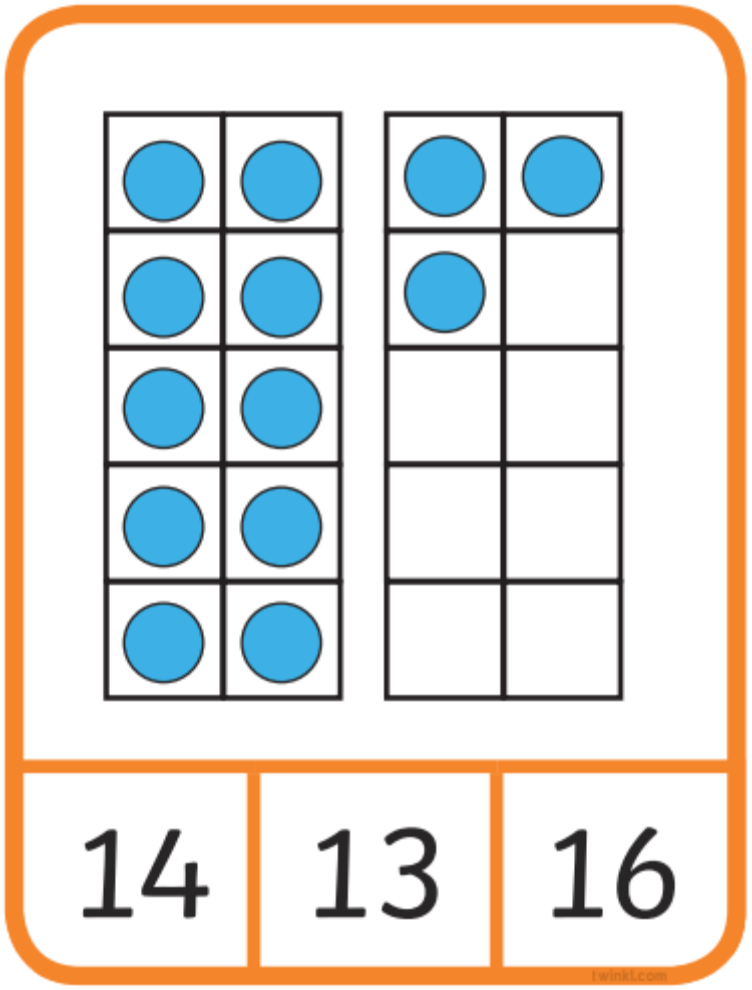
14
13
16

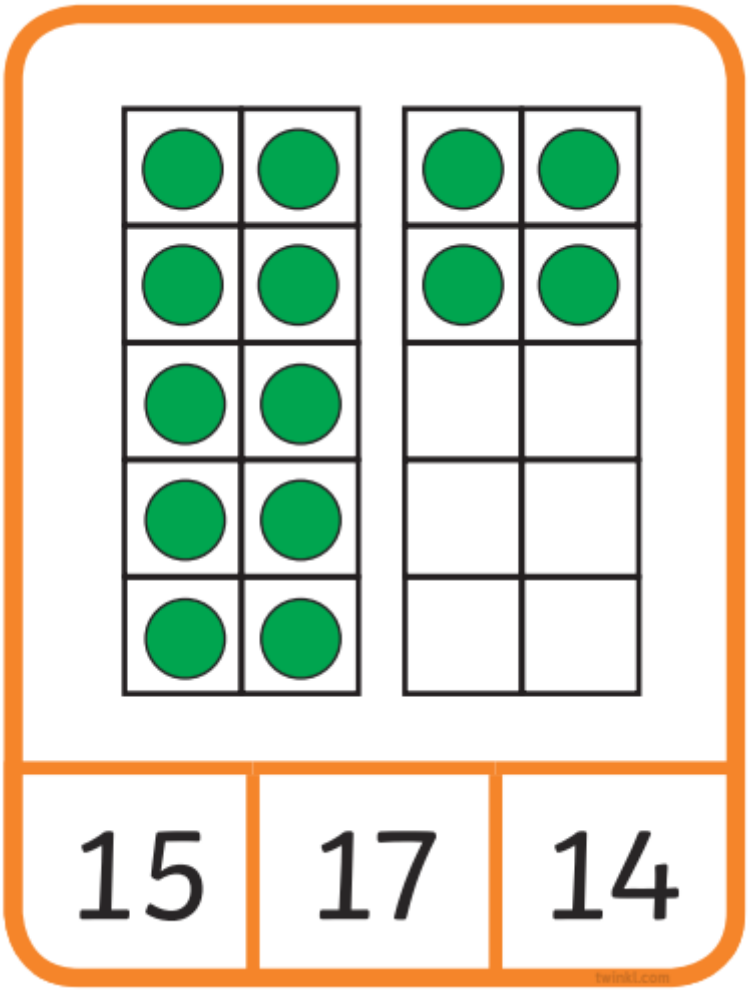
15
17
14

Tens and Ones

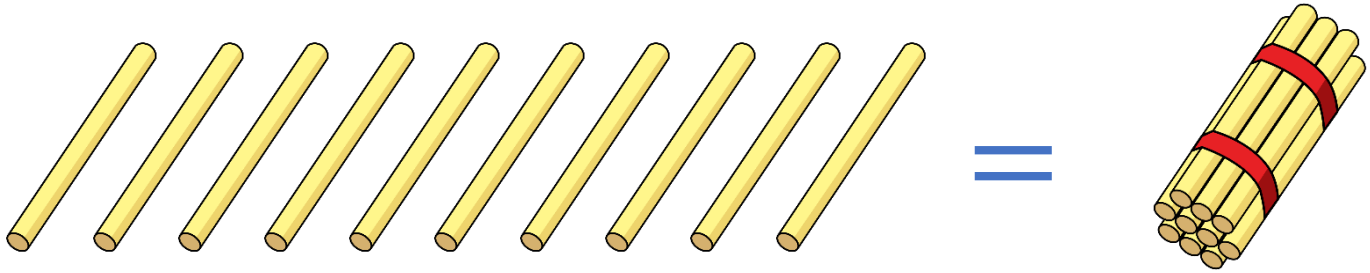

Ten ONES is equal to one TEN.

Tens and Ones

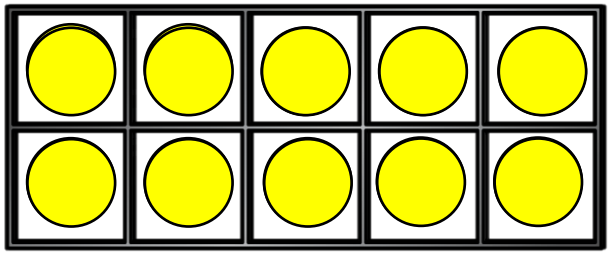

=

One TEN is equal to ten ONES.

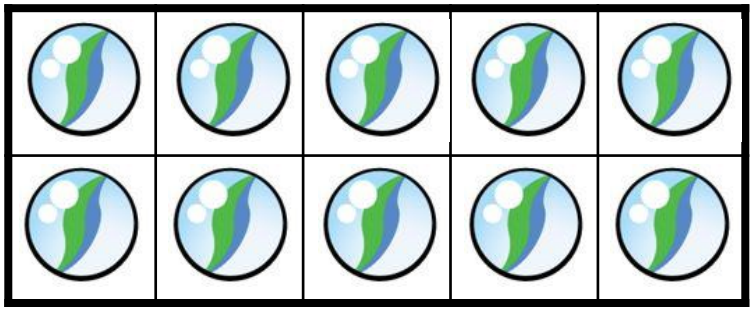

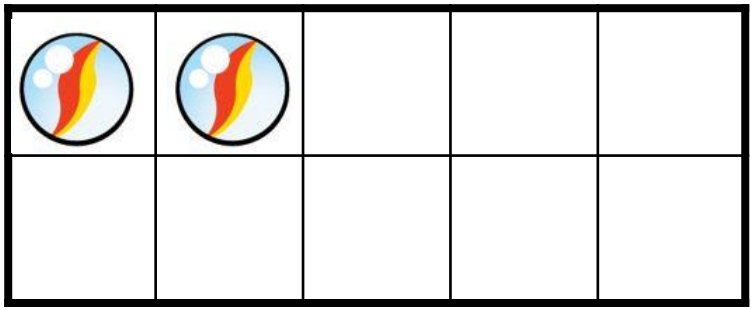

This is 10 marbles. This is 2 marbles.

There are 12 marbles.

Tens and Ones

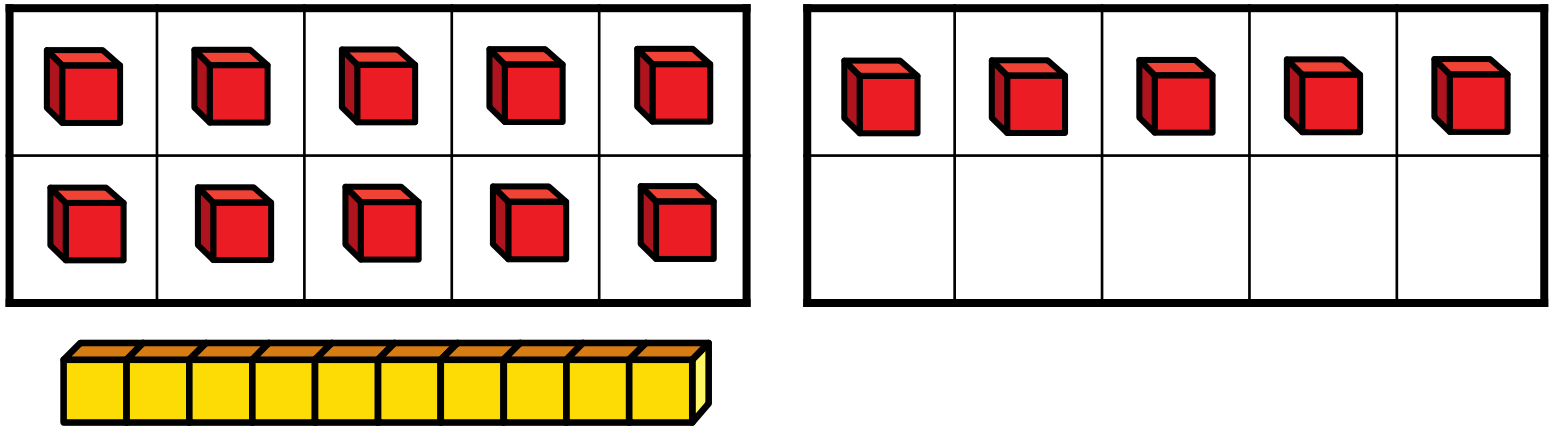

There is 1 ten and 5 ones.

There are 15 blocks.

Have a think

Tens and Ones

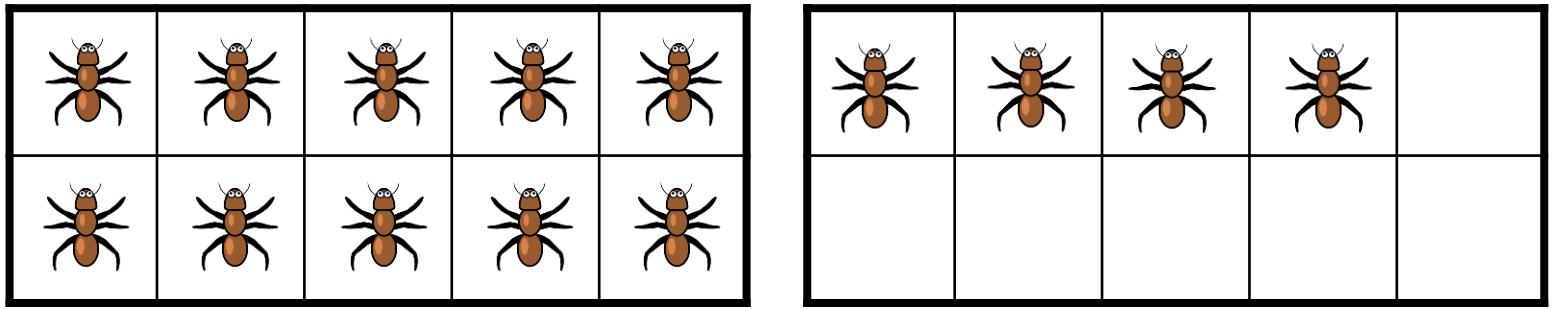

There is 1 ten and 4 ones.

There are 14 ants.

YOUR TURN

Have a go at question 1 on the worksheet

1

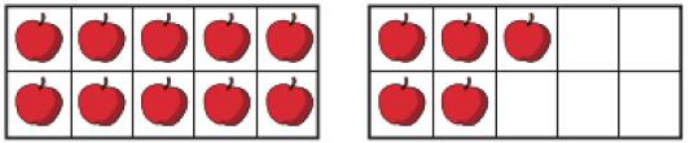

a) How many apples are there?

There is ☐ ten and ☐ ones.

There are ☐ apples.

b)

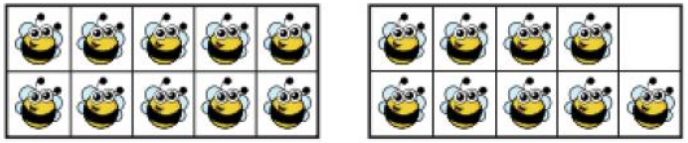

How many bees are there?

There is ☐ ten and ☐ ones.

There are ☐ bees.

White Rose Maths

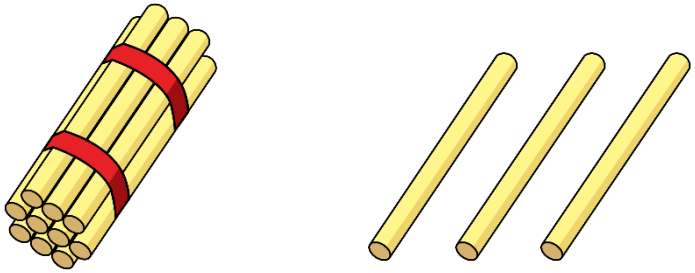

1 ten and 3 ones is equal to 13

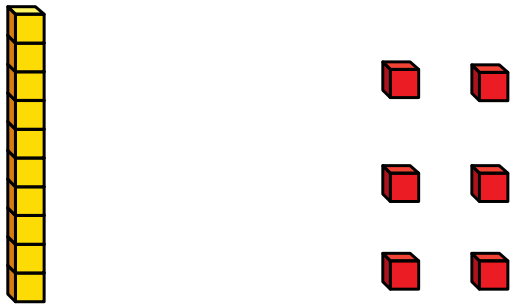

1 ten and 6 ones is equal to 16

Have a think

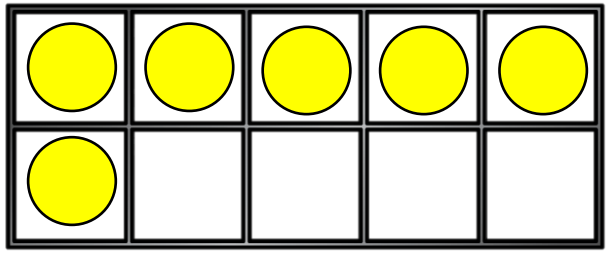

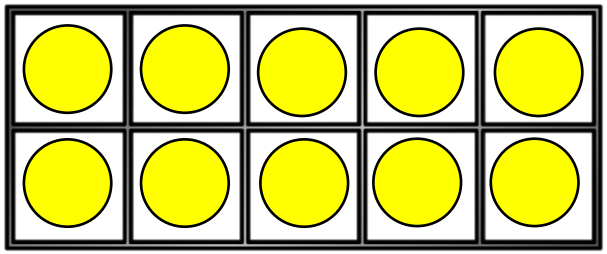

1 ten and 6 ones is equal to 16

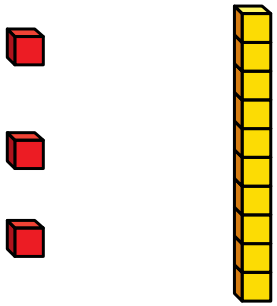

1 ten and 3 ones is equal to 13

13 = 1 ten and 3 ones

sixteen = 1 ten and 6 ones

eighteen = 1 ten and 8 ones

9 = 0 tens and 9 ones

YOUR TURN

Have a go at question 2 on the worksheet

Match the number sentences to the pictures.

1 ten and 7 ones

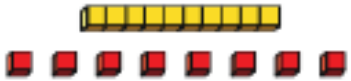

1 ten and 1 one

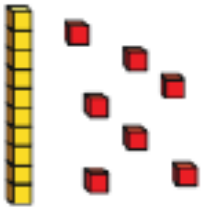

1 ten and 8 ones

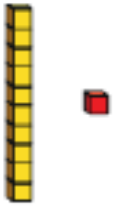

COUNT ONE MORE
ONE LESS

One more

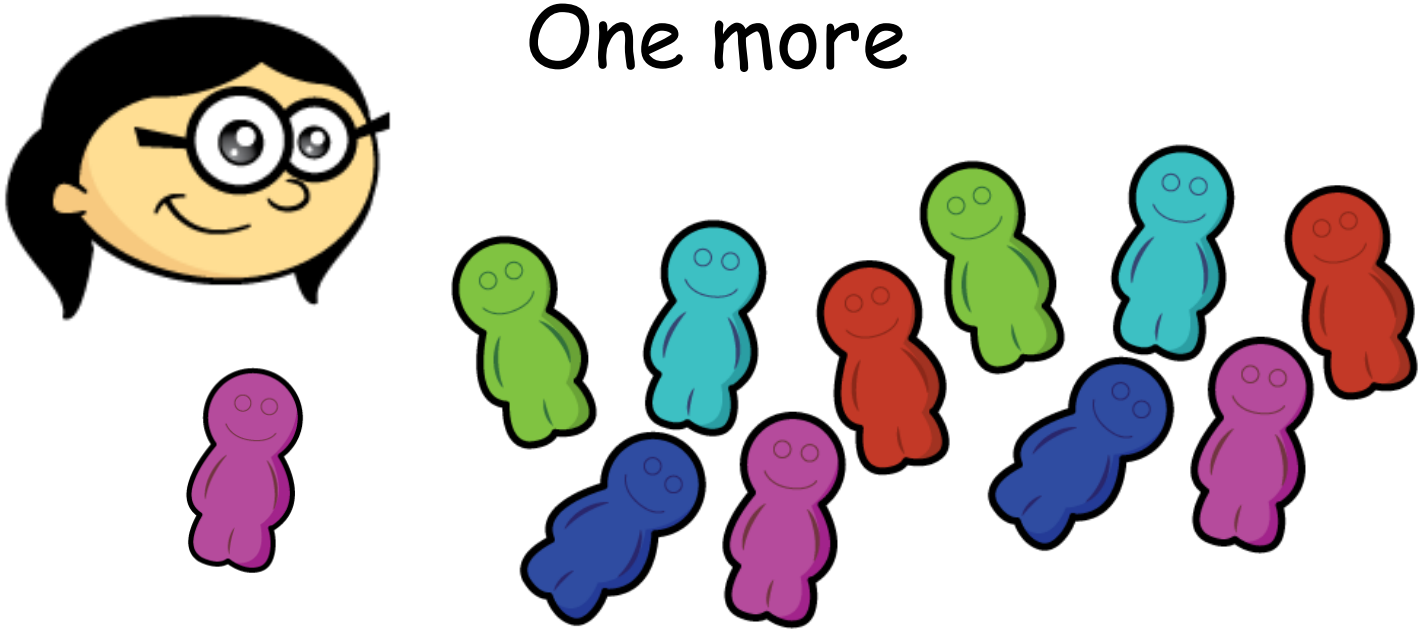

Annie counted 10 gummies in a bag.
She found one more stuck inside.
How many gummies were in the bag?

One more than 10 is 11

One less

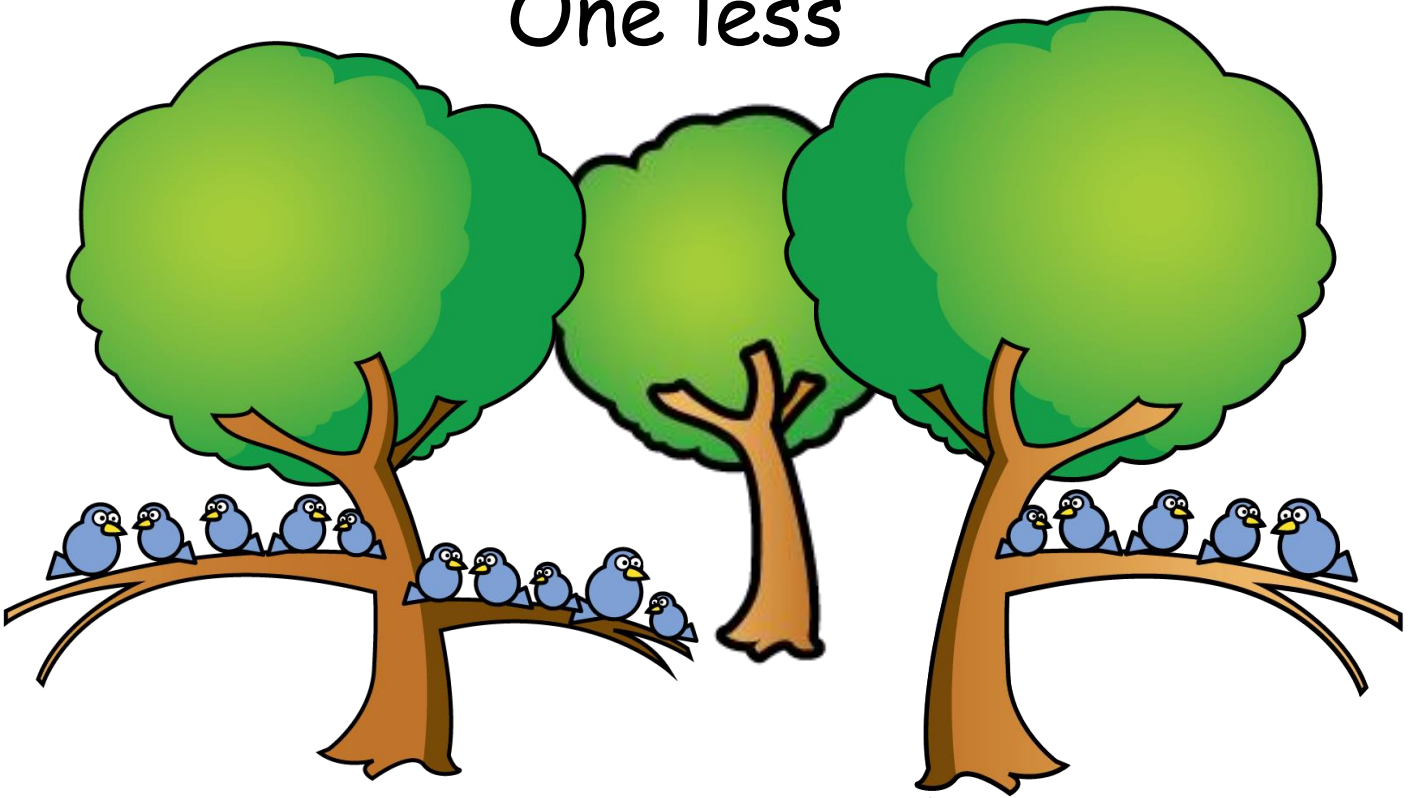

Rosie counted 15 birds this morning.
An hour later she counted one less.
How many birds are there now?

One less than 15 is 14

2 ways to describe a number.

11	12	13	14	15	16	17	18	19	20

17 is one more than 16

17 is one less than 18

Have a think

Can you think of 2 ways to describe this number?

11	12	13	14	15	16	17	18	19	20

12 is one more than 11

12 is one less than 13

3)

Colour these numbers on the track.

- One less than 19
- One more than 14
- One more than 11

10	11	12	13	14	15	16	17	18	19	20

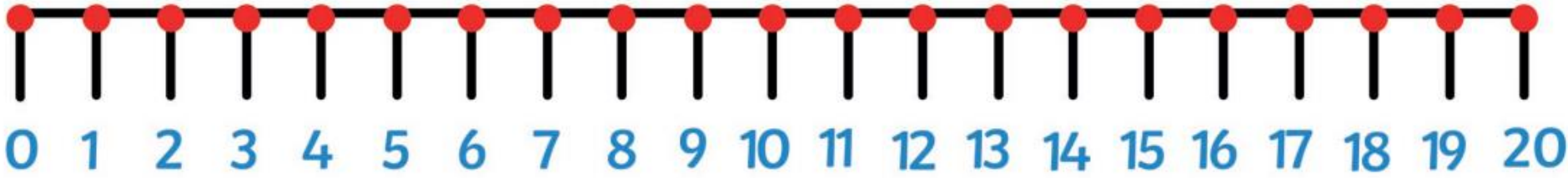

4 Complete the sentences.

a) One more than 17 is ☐

b) One less than twenty is _____.

c) One less than 1 ten and 5 ones is ☐

How many ways can you complete the sentence?

One less than ☐ is one more than ☐