Name;

Lesson 2 w/c 4th January

Tens and ones,

Finding one more

1

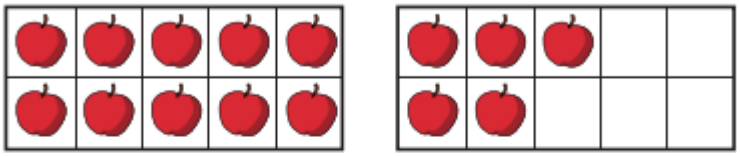

a) How many apples are there?

There is ☐ ten and ☐ ones.

There are ☐ apples.

b)

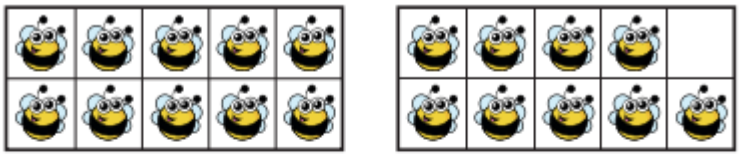

How many bees are there?

There is ☐ ten and ☐ ones.

There are ☐ bees.

2)

Match the number sentences to the pictures.

1 ten and 7 ones

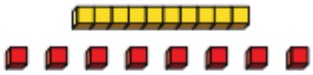

1 ten and 1 one

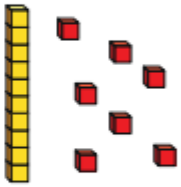

1 ten and 8 ones

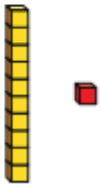

Complete the sentences.

a) 1 ten and 6 ones = ☐

b) ☐ = 1 ten and 3 ones

c) 15 = ☐ ten and ☐ ones

d) 2 tens = ☐

e) 1 ten and 10 ones = ☐

3)

Colour these numbers on the track.

- One less than 19
- One more than 14
- One more than 11

10	11	12	13	14	15	16	17	18	19	20

4 Complete the sentences.

a) One more than 17 is ☐

b) One less than twenty is _____.

c) One less than 1 ten and 5 ones is ☐

5 Complete the sentences.

a) ☐ is one less than 19

b) ☐ is one more than 11

c) 1 ten and 7 ones is one _____ than 16

6 How many ways can you complete the sentence?

One less than ☐ is one more than ☐