ADD BY COUNTING ON ACTIVITY

GET READY

White Rose Maths

1) What comes next? 8, 9, 10, ____

2) 1 ten and 4 ones = _____

3) Can you count from 12 to 17?

4)

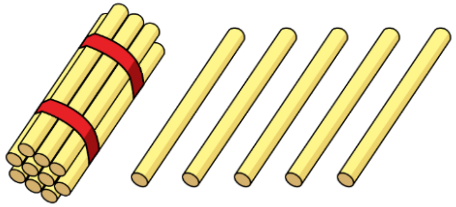

How many straws?

1) What comes next? 8, 9, 10, 11

2) 1 ten and 4 ones = 14

3) Can you count from 12 to 17?

12, 13, 14, 15, 16, 17

4)

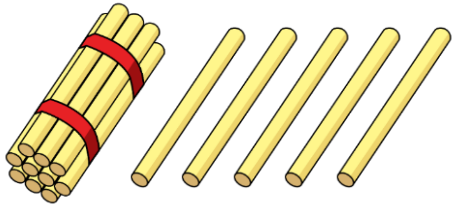

How many straws?

15

LET'S LEARN

Counting on is fun!

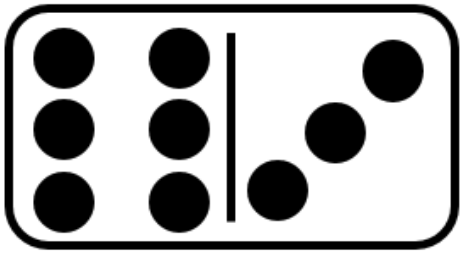

6 + 3

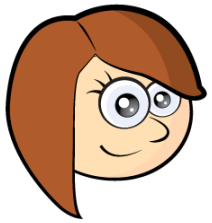

6 7, 8, 9

Have a think

Counting on is fun!

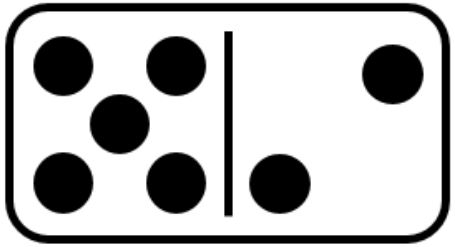

5 + 2

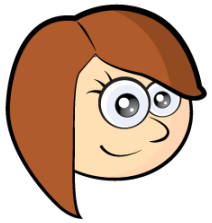

5 6, 7

Have a think

Which way did you count on?

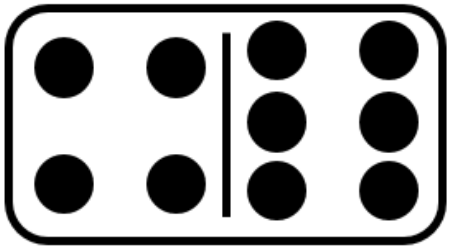

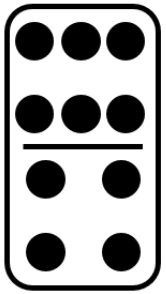

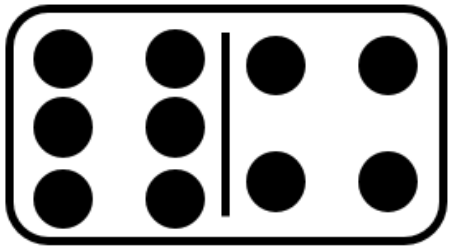

4 + 6

6 + 4

4 5, 6, 7, 8, 9, 10

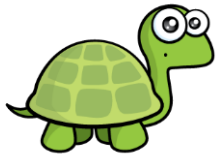

6 7, 8, 9, 10

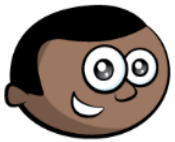

YOUR TURN

Have a go at this activity

Counting on is fun!

Choose a card

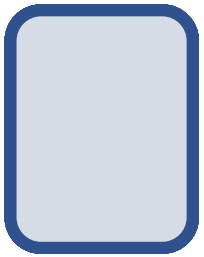

Roll the dice

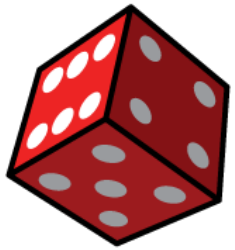

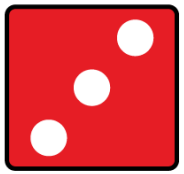

Count on

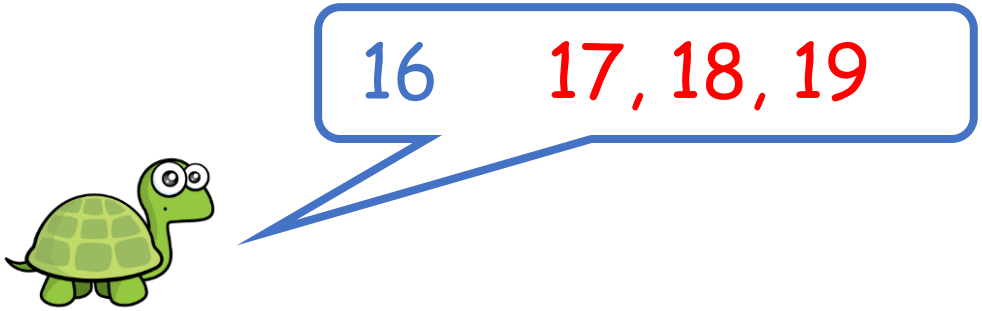

Have a think

Counting on is fun!

Choose a card

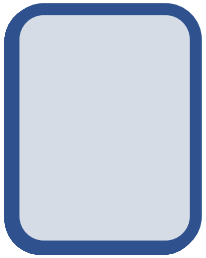

Roll the dice

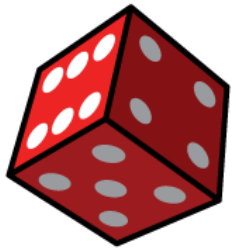

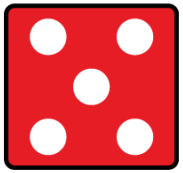

Count on

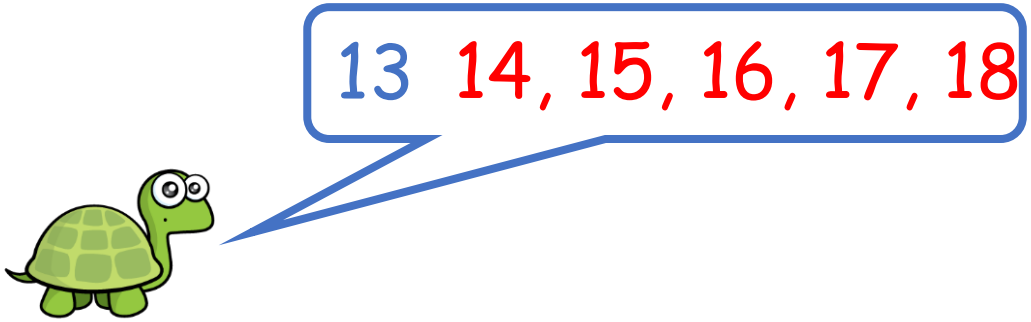

Have a think

Try this yourself!

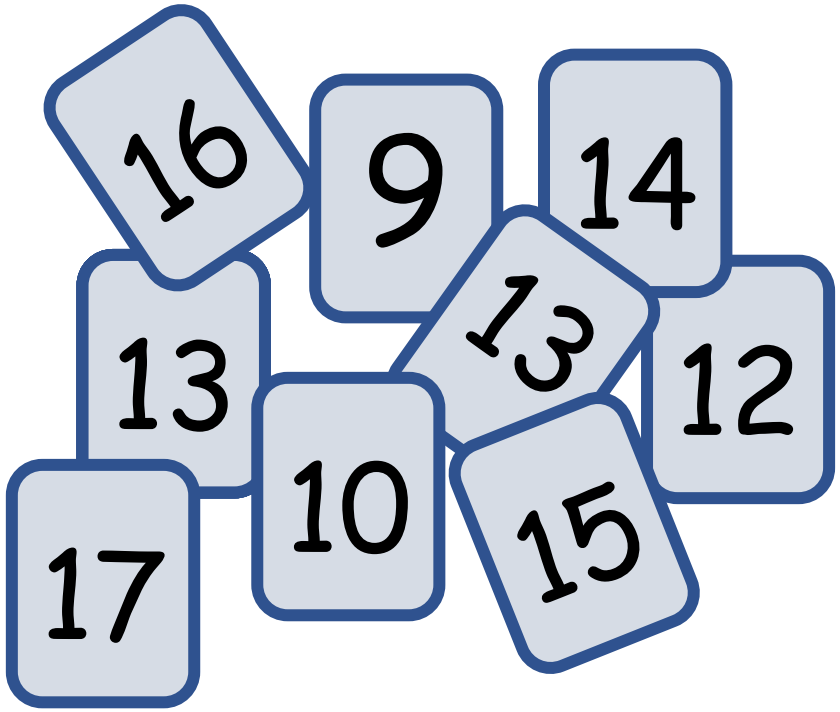

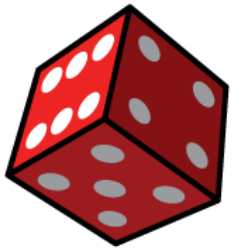

YOUR TURN

Have a go at these activities