
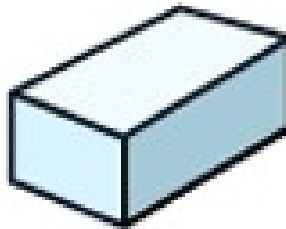




How many 3D shapes can you name?





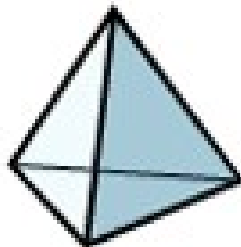
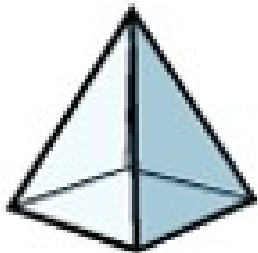
1

2

3

4

5



6

7

8

9

Cone

Hexagonal prism

Cube

Triangular based pyramid

Cuboid

Triangular prism

Sphere

Cylinder

Square based pyramid