ANGLES ABOUT A POINT AND ON A STRAIGHT LINE

EXERCISE 1: ANGLES ON A STRAIGHT LINE

SECTION A: FIND THE MISSING ANGLES AND JUSTIFY YOUR ANSWERS

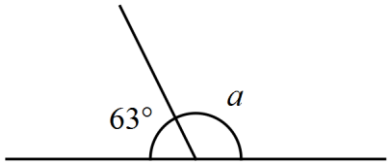

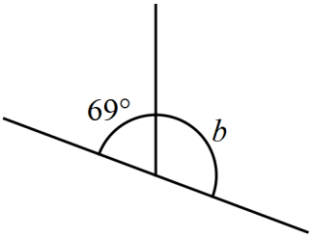

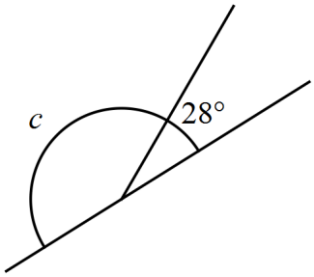

SECTION B: FIND THE MISSING ANGLES AND JUSTIFY YOUR ANSWERS

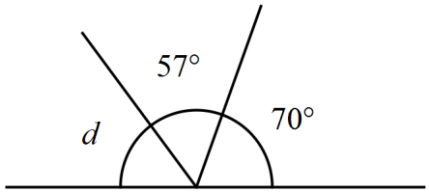

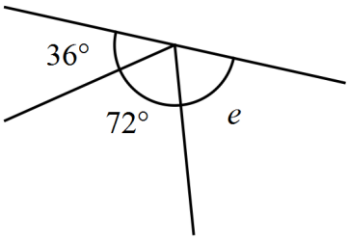

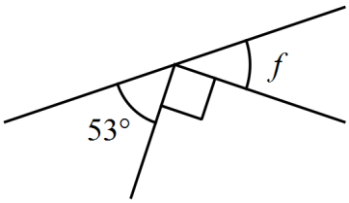

SECTION C: FIND THE MISSING ANGLES AND JUSTIFY YOUR ANSWERS

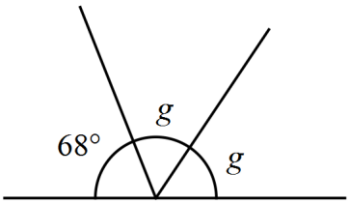

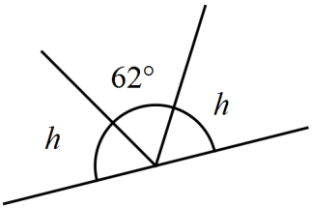

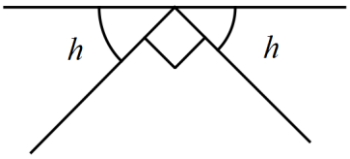

PROBLEM SOLVING: FIND THE VALUE OF x AND JUSTIFY YOUR ANSWER

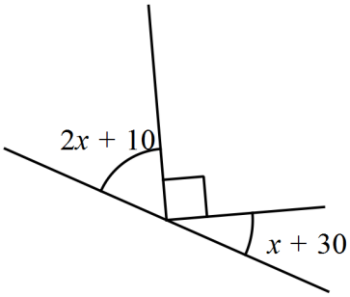

EXERCISE 2: ANGLES ABOUT A POINT

SECTION A: FIND THE MISSING ANGLES AND JUSTIFY YOUR ANSWERS

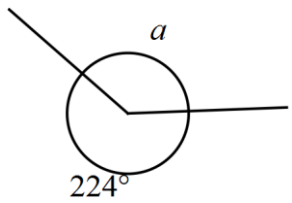

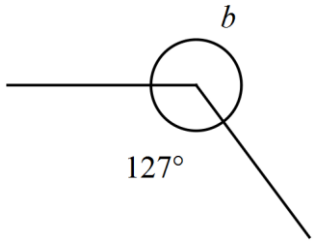

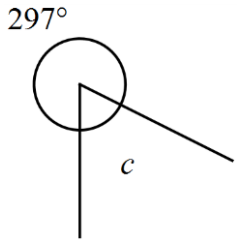

SECTION B: FIND THE MISSING ANGLES AND JUSTIFY YOUR ANSWERS

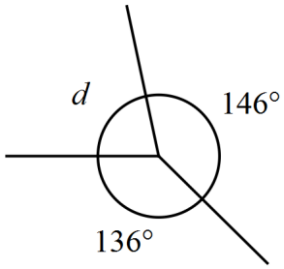

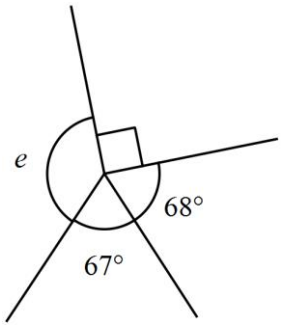

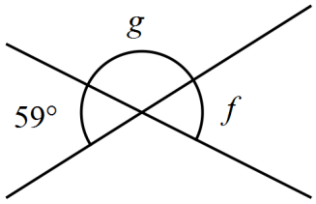

SECTION C: FIND THE MISSING ANGLES AND JUSTIFY YOUR ANSWERS

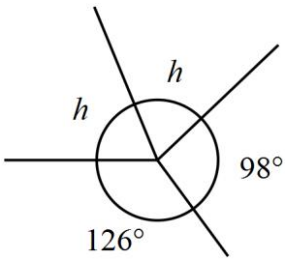

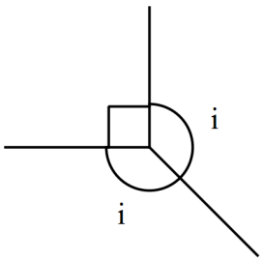

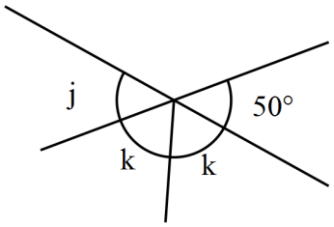

PROBLEM SOLVING: FIND THE VALUE OF x AND JUSTIFY YOUR ANSWER

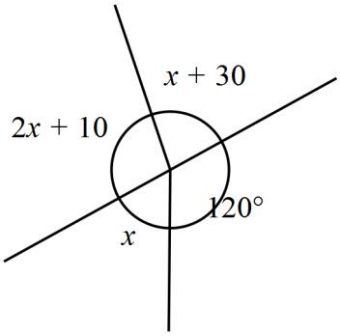