Compare lengths and heights

1

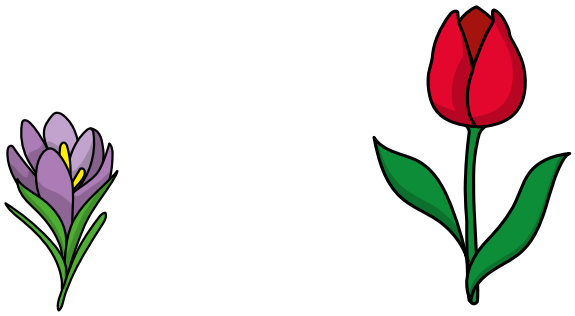

a) Tick the taller flower.

b)

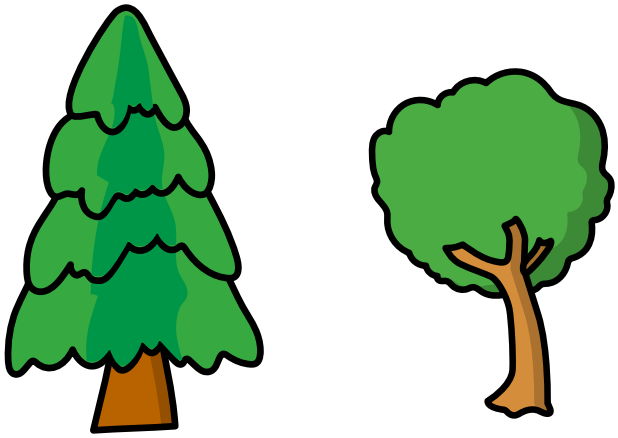

Tick the shorter tree.

c)

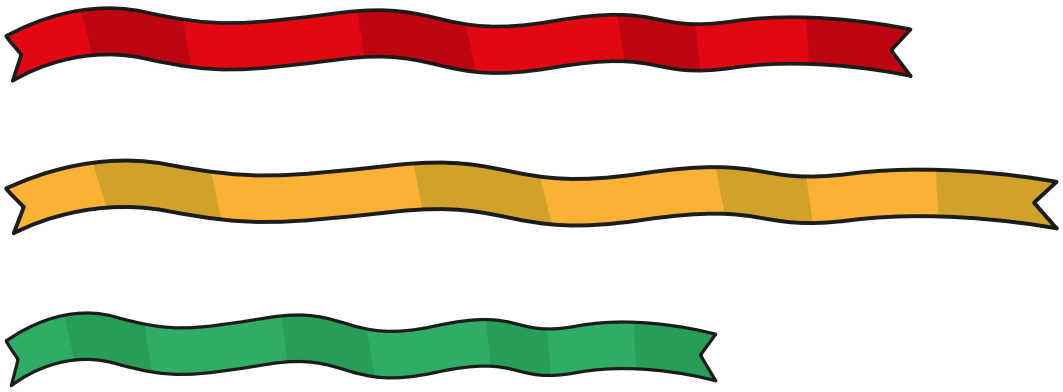

Tick the longest ribbon.

d)

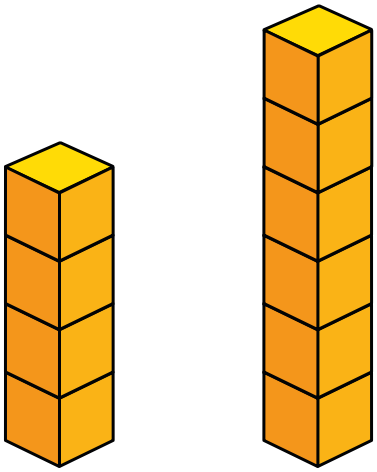

Tick the taller tower.

2 Complete the sentences.

A

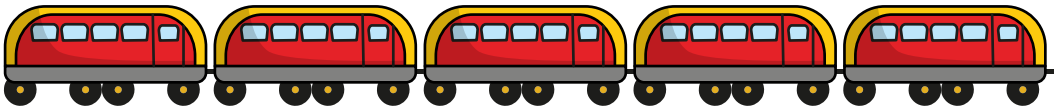

B

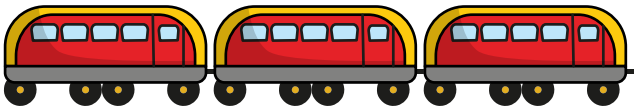

C

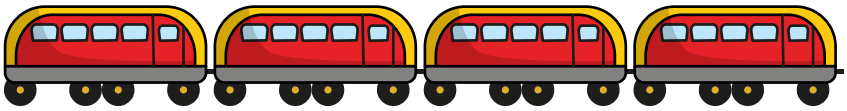

- C is longer than _____
- _____ is the longest train.
- _____ is the shortest train.

3

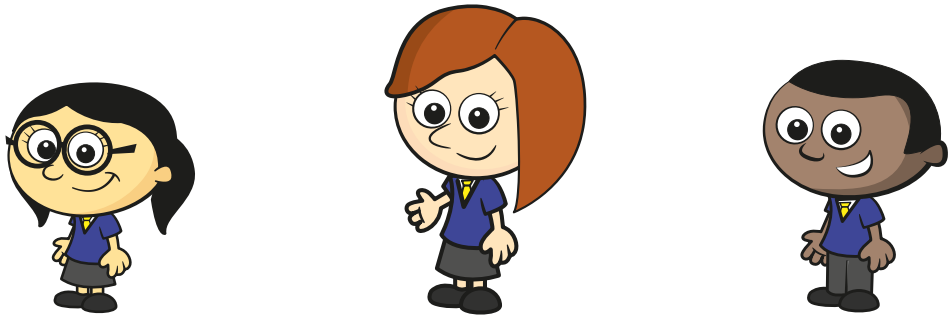

Complete the sentences.

Annie | Rosie | Mo

a) _____ is the tallest.

b) Mo is taller than _____.

c) _____ is the shortest.

Compare the heights of your friends.

© White Rose Maths 2019