Monday challenges

Dexter makes a tally chart of the animals he saw at the zoo

Animal	Tally
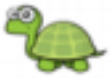	卌
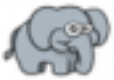	IIII
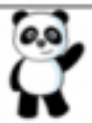	II
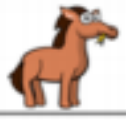	卌 II

Tick one box below that shows all of the animals Dexter saw and explain why the others are incorrect.

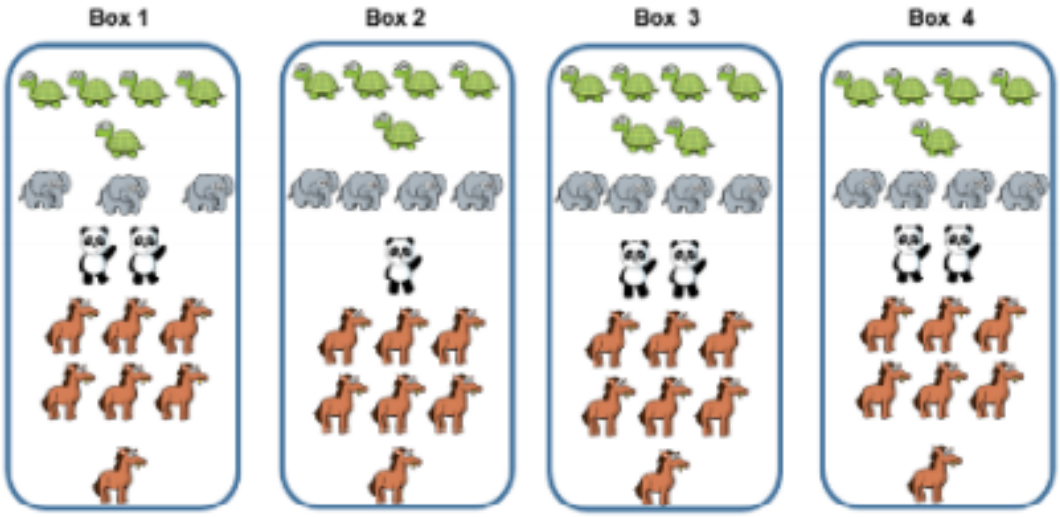

Jack and Whitney have carried out a traffic survey.

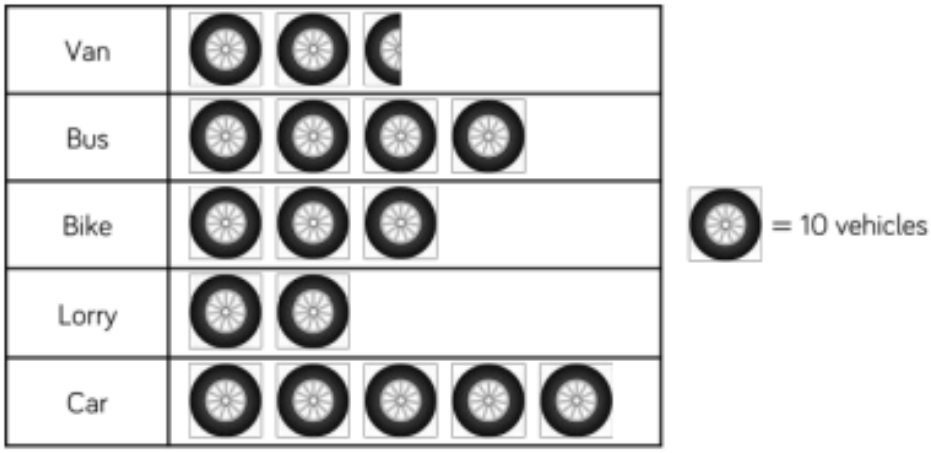

Jack says;

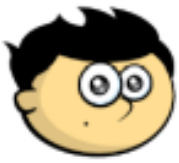

If I add the number of lorries and bikes together then it will be equal to the number of cars

Is he right? Convince me.

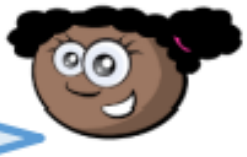

Whitney says;

To find the total number of vehicles I need to count the symbols. There are 16 and a half vehicles.

Is she correct? Explain your answer.