Thursday Optional Challenge

Question 1 -

Sort 3D Shapes

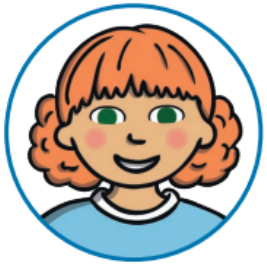

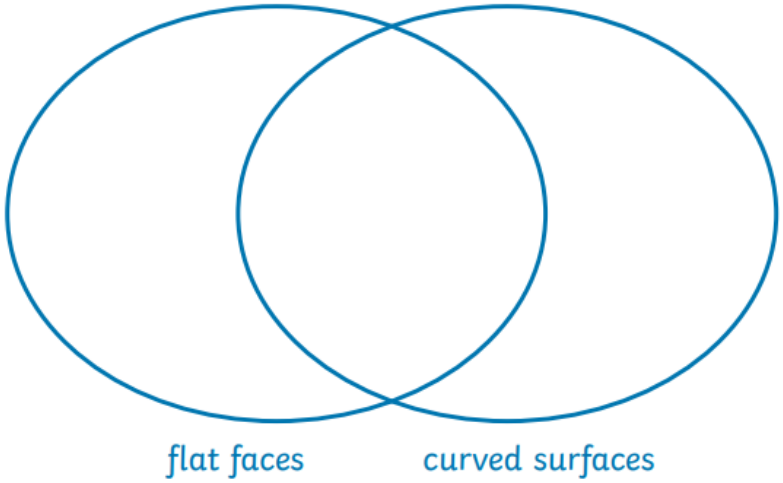

Anna is investigating shapes.

Some shapes have both flat faces and curved surfaces.

Is she correct?

Sort 3D shapes into a Venn Diagram and explain what you notice.

Question 2 -

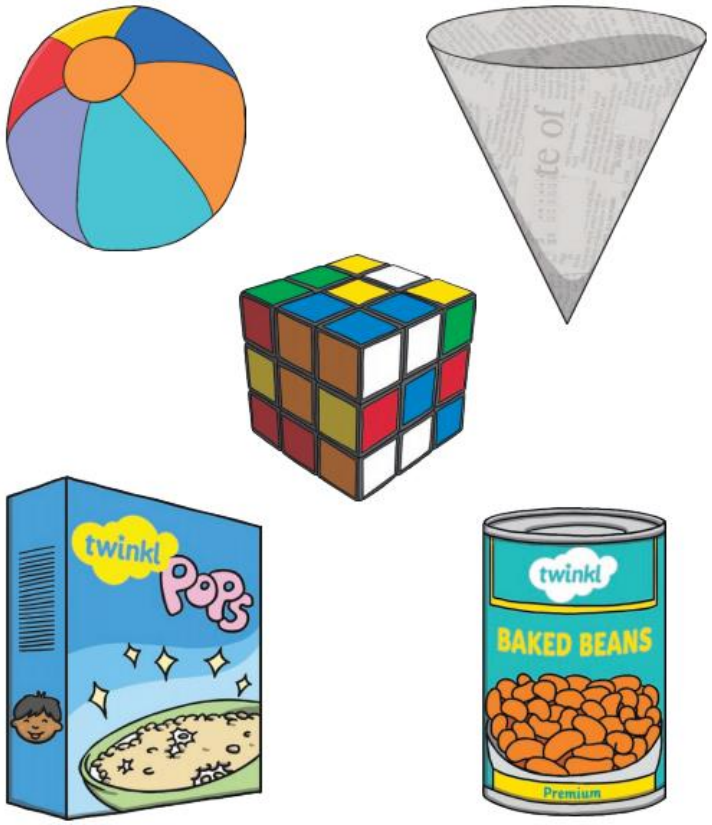

Sort 3D Shapes

How many ways can you sort these shapes into groups?